Join Whatsapp
www.freejobalert.com
Free Job Alert .com
Download App

Bihar B.Ed CET Question Paper 2023

FreeJobAlert.com

Join Whatsapp
www.freejobalert.com Free Job Alert .com
Download App

SECTION-I: GENERAL ENGLISH COMPREHENSION

Passage: "Not all agricultural societies become civilizations, but no civilization can become one without passing through the stage of agriculture. This is because at some stage in the development of agriculture, as productivity improves, not all people would need to be engaged in producing or procuring food. A significant number of people could be freed up to pursue outer activities such as building walls or monuments for new cities; making new tools, weapons and jewellery: organizing long-distance trade: creating new artistic masterpieces; coming up with new inventions keeping accounts, and perhaps constructing new public infrastructure such as irrigation canals that further improve the productivity of agriculture, thus realizing even more people to do new things. This can happen, of course, only if a society that has transitioned to high productivity agriculture has also, at some stage in its evolution, found a way to channel the bonanza of free time into other work fruitfully. In the ancient world, this often involved creating new ideologies and new hierarchies or power structures to coerce or otherwise convince large groups of people to devote their time to the new tasks for very little reward."

1. Which word in the passage means 'changeover'?
(A) Transitioned
(B) Channel
(C) Coerce
(D) Hierarchies

2. People as groups were convinced to do new work through:
(A) reward, force and community persuasions.
(B) ideologies, hierarchies and power structures.
(C) excessive agricultural products.
(D) very high rewards.

3. What kind of agriculture based societies would emerge as civilizations?
(A) Societies which achieved high productivity in agriculture had the opportunity to find time for other work.
(B) Societies which depended on agriculture completely moved to other fruitful work so as to move to many places.
(C) Societies which transitioned from one stage of agriculture to another.
(D) Societies which could not do agriculture for lack of resources moved to other work.

FreeJobAlert.com

Join Whatsapp
www.freejobalert.com Free Job Alert .com
Download App

4. A significant number of people were sent to carry out other work from agriculture because:
(A) there were insufficient agricultural products.
(B) people were needed to build monuments, weapons, jewellery, etc.
(C) there were sufficient agricultural products.
(D) this enabled the development of civilizations.

5. Which one of the following statements is true according to the author?
(A) Agriculture has always been part of all civilizations.
(B) Agriculture gave birth to new civilizations.
(C) Not all civilizations have undergone the processes of agriculture.
(D) Communities discontinued agriculture to become civilizations.

Directions: Choose the alternative which best expresses the meaning of the idiom/phrase:

6. The actress took Cue from her brother and became successful:
(A) some help
(B) a hint
(C) some money
(D) learnt acting

Directions: Selecting the correct sentence:

7. (A) A good teacher provides a student all the useful information.
(B) A good teacher provides to a student all the useful information.
(C) A good teacher provides a student with all the useful information.
(D) A good teacher provides to student with all the useful information.

Directions: One word substitution:

8. A process involving too much official formality:
(A) Bureaucracy
(B) Nepotism
(C) Red-tapism
(D) Diplomacy

9. One who leaves his own country to settle in another:
(A) Foreigner
(B) Tourist
(C) Native
(D) Emigrant

Directions: Complete the sentences with suitable alternatives:

FreeJobAlert.com

Join Whatsapp
www.freejobalert.com Free Job Alert .com
Download App

10. Oh! such a pretty girl. Whom has she _____?
(A) taken after
(B) took after
(C) taken by
(D) took by

11. You _____ to finish this on time because you have no choice.
(A) may have
(B) could have
(C) have
(D) needn't

12. There is no limit _____ the wants of man.
(A) for
(B) to
(C) of
(D) off

13. The tennis tournament is open to both _____ and professionals.
(A) amateur's
(B) mutures
(C) pros
(D) amateurs

14. _____ our freedom is in danger.
(A) Arise
(B) Rise
(C) Raise
(D) Arose

15. The punch made the boxer, _____ with pain.
(A) wince
(B) gap
(C) grumble
(D) fumble

SECTION-II: GENERAL HINDI (सामान्य हिन्दी)गद्यांश:

"साहित्य तो एक सात्विक जीवन है। उसे कठिन तपस्या और महान यज्ञ समझाना चाहिए। जहाँ व्यक्ति के व्यक्तित्व के कोई स्वतंत्र विषय नहीं रह जाते उच्च साहित्य को वह भाप-भूमि है। यहाँ अपरिग्रह का साम्राज्य है फोटो नहीं खींचे जाते। यहाँ वाणी मौन रहती है गाथा गाने में सुख नहीं मानती। उस उच्च स्तर से जितने क्रियाकलाप होते हैं, आत्म प्रेरणा से होते हैं पर आज दिन हिन्दी में आत्म-प्रेरणा और आत्मकथा का नाम लेना पाखण्ड बढ़ाना है। हमारे देश में आत्मकथा लिखने की परिपाटी नहीं रही।"

FreeJobAlert.com

Join Whatsapp
www.freejobalert.com Free Job Alert .com
Download App

16. हिन्दी में किस विधा को पाखण्ड कहा गया है?

(A) गाथा को

(B) आत्मप्रेरित संस्मरण को

(C) आत्मकथा को

(D) इनमें से कोई नहीं

17. किस देश में आत्मकथा लिखने की परिपाटी नहीं रही?

(A) भारतवर्ष में

(B) उत्तर प्रदेश में

(C) रूस में

(D) अमेरिका में

18. उच्च स्तर के क्रियाकलाप किससे होते हैं?

(A) आत्मानुभव से

(B) आत्म प्रेरणा से

(C) आत्म कथन से

(D) आत्मावलोकन से

19. उच्च साहित्य की भावभूमि क्या है?

(A) जहाँ व्यक्ति स्वतंत्र विषय नहीं चुन सकता

(B) जहाँ लेखक के व्यक्तित्व की स्वतंत्रता नहीं रहती

(C) जहाँ व्यक्ति को लिखने की स्वतंत्रता नहीं रहती

(D) जहाँ व्यक्तित्व के कोई स्वतंत्र विषय नहीं रह जाते

20. साहित्य को क्या माना गया है?

(A) कठिन साधना और तपस्या

(B) लेखन का महान यज्ञ

(C) कठिन तपस्या और महान यज्ञ

FreeJobAlert.com

Join Whatsapp
www.freejobalert.com Free Job Alert .com
Download App

(D) लेखन तपस्या और कठिन साधना

21. 'लेखक' शब्द के अन्त में कौन-सा प्रत्यय लगा हुआ है?

(A) क

(B) इक

(C) आक

(D) अक

22. त्रिफला में कौन-सा समास है?

(A) कर्मधारय

(B) अव्ययीभाव

(C) द्वंद्व

(D) द्विगु

23. रेलगाड़ी शब्द है:

(A) तत्सम

(B) देशज

(C) विदेशज

(D) संकर

24. किस वाक्य में अपादान कारक है?

(A) राम ने रावण को तीर से मारा।

(B) मोहन से अब सहा नहीं जाता।

(C) हिमालय से गंगा निकलती है।

(D) चाकू से फल काटो।

25. 'कमल' का पर्यायवाची शब्द है?

(A) रजनीगंधा

(B) गुलाब

FreeJobAlert.com

Join Whatsapp
www.freejobalert.com Free Job Alert .com
Download App

(C) अम्बुज

(D) मल्लिका

26. 'मुख्य' का विलोम शब्द है?

(A) विमुख

(B) प्रतिमुख

(C) गौण

(D) सामान्य

27. 'तेल देखो तेल की धार देखो' का अर्थ है:

(A) लापरवाही से नुकसान होता है

(B) तेल की धार देखकर तेल का परीक्षण करना

(C) काम करते समय उसकी पहचान करना

(D) रुख पहचानना

28. किस रस को रसराज कहा जाता है?

(A) श्रृंगार रस

(B) हास्य

(C) उत्साह

(D) वीर रस

29. किस शब्द की वर्तनी शुद्ध है?

(A) आधीन

(B) व्यवहारिक

(C) मिष्ठान्न

(D) अत्यधिक

FreeJobAlert.com

Join Whatsapp
www.freejobalert.com Free Job Alert .com
Download App

30. दैवज्ञ का अर्थ है:

(A) देवता

(B) ज्योतिषी

(C) अहार

(D) सृष्टा

SECTION-III: LOGICAL AND ANALYTICAL REASONING

31.

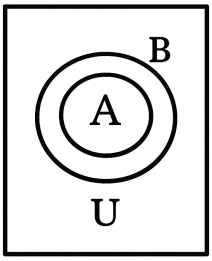

Which of the following is correct based on the Venn diagram? (Image shows Circle A inside Circle B)

(A) A is subset of B

(B) B is subset of A

(C) U is subset of A and B

(D) U is subset of A

32. Look at this series: U32, V29, ____, X23, Y20. What number should fill the blank?

(A) W26

(B) W17

(C) Z17

(D) Z26

33. A person writes all the numbers from 0 to 99. The number of times digit 3 will be written is:

FreeJobAlert.com

Join Whatsapp
www.freejobalert.com
Free Job Alert .com
Download App

(A) 18

(B) 19

(C) 20

(D) 21

34. Arrange the following words in a meaningful sequence:

1. Bill,

2. Treatment,

3. Doctor,

4. Diagnosis,

5. Patient.

(A) 5, 3, 4, 2, 1

(B) 1, 2, 3, 4, 5

(C) 3, 2, 1, 4, 5

(D) 2, 5, 3, 1, 4

35. A book always has:

(A) Pages

(B) Story

(C) Binding

(D) Content

36. Find the median of the given set of numbers: 2, 6, 6, 8, 4, 2, 7, 9.

(A) 6

(B) 8

(C) 4

(D) 5

FreeJobAlert.com

Join Whatsapp
www.freejobalert.com
Free Job Alert .com
Download App

37. Find the sum of all numbers divisible by 6 between 100 to 400:

(A) 12,550

(B) 12,450

(C) 11,450

(D) 11,550

38. If a 30 m. ladder is placed against a 15 m. wall such that it just reaches the top of the wall, then the elevation is equal to:

(A) 45 degree

(B) 30 degree

(C) 60 degree

(D) 50 degree

39.

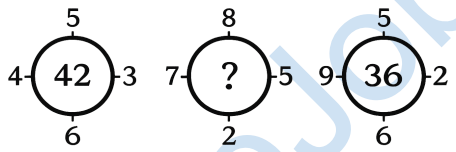

Find the missing numbers in the table provided:

(A) 50

(B) 51

(C) 53

(D) 48

40. Insert the numerical signs in the following: 8821= 14

(A) -, +, -

(B) -,/, +

FreeJobAlert.com

Join Whatsapp
www.freejobalert.com Free Job Alert .com
Download App

(C) *,/, -

(D) +, -, *

41. If 84*13 = 8, 37* 13 = 6, 26* 11 = 6 then 56* 22 = ?$

(A) 36

(B) 39

(C) 07

(D) 11

42. Statement: Should students study in early hours of morning?

Arg 1: Yes, mind is fresh and alert at that time.

Arg 2: No, early risers feel sleepy throughout the day.

(A) Only Arg. 1 is strong

(B) Only Arg. 2 is strong

(C) Both the arguments are strong

(D) Neither 1 nor 2 is strong

43. If GUN is coded as HVO. Find the code for PEN.

(A) QFO

(B) CDP

(C) RST

(D) NOT

44. Scissors : Cloth :: ?

(A) Axe : Wood

(B) Stone : Grinder

FreeJobAlert.com

Join Whatsapp
www.freejobalert.com Free Job Alert .com
Download App

(C) Knife : Stone

(D) Sickle : Brick

45. Arrange the words in a meaningful sequence:

1. Family,

2. Community,

3. Member,

4. Locality,

5. Country.

(A) 3, 1, 2, 4, 5

(B) 3, 1, 2, 5, 4

(C) 3, 1, 4, 2, 5

(D) 3, 1, 4, 5, 2

46. Anil walks 3 km north, turns left and walks 2 km. He turns left again and walks 3 km. At this point he turns left and walks 3 km. How far is he from the starting point?

(A) 01 km.

(B) 02 km.

(C) 03 km.

(D) 04 km.

47.

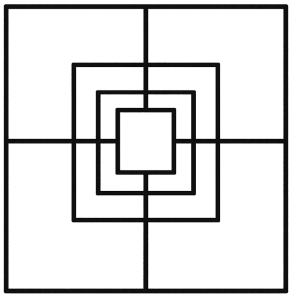

Find the number of squares in the provided figure:

FreeJobAlert.com

Join Whatsapp
www.freejobalert.com
Free Job Alert .com
Download App

(A) 13

(B) 15

(C) 16

(D) 14

48.

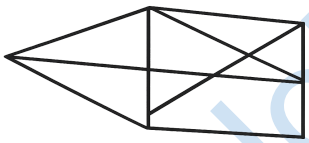

Find the number of triangles in the provided figure:

(A) 12

(B) 14

(C) 15

(D) 13

49.

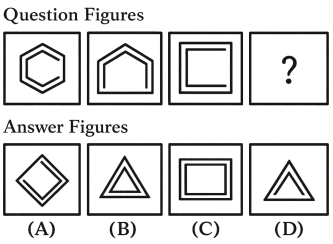

Replace the empty box in the pattern:

FreeJobAlert.com

Join Whatsapp
www.freejobalert.com
Free Job Alert .com
Download App

(A) A

(B) B

(C) C

(D) D

50. Look at this series: 07, 10, 08, 11, 09, 12, ... What number should come next?

(A) 07

(B) 10

(C) 12

(D) 13

51. A man walking towards east takes a 270 degree clockwise turn. In which direction is he walking now?

(A) South

(B) West

(C) East

(D) North

52. In a row of 40 students, Sheela is 5th from the right of Saurabh, who is 18th from the right end. Find the rank of Sheela from the left end?

(A) 30

(B) 29

FreeJobAlert.com

Join Whatsapp
www.freejobalert.com Free Job Alert .com
Download App

(C) 26

(D) 28

53. Select the odd one out:

(A) JMSU

(B) IMPV

(C) YTSR

(D) AEKM

54. Identify the reasoning: "A person without a goal is like a computer without a program."

(A) Hypothetical

(B) Deductive

(C) Inductive

(D) Analogical

55. Statement-I: To obvert a proposition, we change its quality and replace the predicate term with its complement. Statement-II: Obversion is valid for any standard form categorical proposition.

(A) Both statement I and II are true

(B) Both statement I and II are false

(C) Statement I is true but II is false

(D) Statement I is false but II is true

SECTION-IV: GENERAL AWARENESS

56. In the context of Internet, what is the full form of URL?

(A) User Requested Link

(B) Unique Request Locator

(C) Ultimate Response Location

FreeJobAlert.com

Join Whatsapp
www.freejobalert.com Free Job Alert .com
Download App

(D) Uniform Resource Locator

57. Who is known as the father of Blue Revolution in India?

(A) Verghese Kurien

(B) Sam Pitroda

(C) Hiralal Chaudhary

(D) M.S. Swaminathan

58. Who was the first Chief Justice of India?

(A) S.R. Das

(B) Harilal J. Kania

(C) A.K. Sarkar

(D) Mehr Chand Mahajan

59. Konkan Naval Exercise is conducted between which two countries?

(A) India - Bangladesh

(B) India - Sri Lanka

(C) India - United Kingdom

(D) India - China

60. 'Sangai Festival' is a cultural festival celebrated in which state?

(A) West Bengal

(B) Odisha

(C) Manipur

(D) Assam

61. Who is the author of the book 'Fearless Governance'?

(A) V. Narayanasamy

(B) Swati Chaturvedi

FreeJobAlert.com

Join Whatsapp
www.freejobalert.com
Free Job Alert .com
Download App

(C) P. Chidambaram

(D) Kiran Bedi

62. Which actor's autobiography is titled 'Khullam Khulla'?

(A) Ranbir Kapoor

(B) Raj Kapoor

(C) Rishi Kapoor

(D) Rajiv Kapoor

63. The Jnanpith Award is given for excellence in which of the following fields?

(A) Medicine

(B) Social Work

(C) Literature

(D) Cinema

64. Jahangir Khan is famous in which sport?

(A) Squash

(B) Boxing

(C) Cricket

(D) Hockey

65. Which of the following International Tennis Tournaments is held on grass court?

(A) French Open

(B) US. Open

(C) Australian Open

(D) Wimbledon

FreeJobAlert.com

Join Whatsapp
www.freejobalert.com Free Job Alert .com
Download App

66. What is the causal agent of Chikungunya?

(A) Non-Chlorophyllous bacterium

(B) Nematode

(C) Virus

(D) Fungus

67. The basic functional unit of Kidney is:

(A) Henle's loop

(B) Nephron

(C) Nephridium

(D) Pyramid

68. 20, August is celebrated as:

(A) Earth Day

(B) Sadbhavana Diwas

(C) No Tobacco Day

(D) None of these

69. The oldest among the spoken literary languages of South India is:

(A) Kannada

(B) Malayalam

(C) Telugu

(D) Tamil Language

FreeJobAlert.com

Join Whatsapp
www.freejobalert.com Free Job Alert .com
Download App

70. A Non-Banking Financial Company (NBFC) is a company registered under the:

(A) RBI Act, 1934

(B) Company Act, 1956

(C) NBFC Act, 1956

(D) Government Securities Regulation, 1913

71. Who was the first Indian to receive Nobel Prize in literature?

(A) Mother Teresa

(B) C.V. Raman

(C) Rabindra Nath Tagore

(D) Sarojini Naidu

72. Which institution released the report titled "Tobacco: Poisoning Our Planet"?

(A) NITI Ayog

(B) World Health Organisation

(C) UNICEF

(D) Ministry of Health and Family Welfare

73. Who among the following is the Governor of Bihar?

(A) Shiv Pratap Shukla

(B) Phagu Chauhan

(C) R.S. Gavai

(D) Rajendra Vishwanath Arlekar

74. Who propounded system analysis approach?

(A) David Easton

(B) Gabriel Almond

FreeJobAlert.com

Join Whatsapp
www.freejobalert.com Free Job Alert .com
Download App

(C) Robert Dahl

(D) Catlin

75. Which God came to occupy the supreme position in the Later Vedic Period?

(A) Indra

(B) Agni

(C) Prajapati

(D) Pushan

76. Arrange the following in chronological order:

i. Soviet invasion of Afghanistan,

ii. Fall of the Berlin wall,

iii. Disintegration of the Soviet Union,

iv. Russian Revolution.

(A) i, ii, iii, iv

(B) ii, iii, iv, i

(C) iv, iii, ii, i

(D) iv, i, ii, iii

77. The group of 18 officers of Chandra Gupta Maurya was called:

(A) Amatya

(B) Rajjuk

(C) Mantriparishad

(D) Tirtha

FreeJobAlert.com

Join Whatsapp
www.freejobalert.com Free Job Alert .com
Download App

78. Which is a central problem of an economy?

(A) Allocation of resources

(B) Optimum utilisation of resources

(C) Economic development

(D) All of these

79. A computer system includes:

(A) Hardware

(B) Software

(C) Peripheral devices

(D) All of these

80. IC chips used in computers are made with:

(A) Gold

(B) Silicon

(C) Copper

(D) Silver

81. What is the speed of computer measured in?

(A) Nanoseconds

(B) Kilo seconds

(C) Gigahertz

(D) Megabytes

82. Entomology is the science that studies:

(A) Behaviour of human beings

(B) Insects

(C) The origin and history of technical and scientific terms

FreeJobAlert.com

Join Whatsapp
www.freejobalert.com Free Job Alert .com
Download App

(D) The formation of rocks

83. Most highly intelligent mammals are:

(A) Whales

(B) Dolphins

(C) Elephants

(D) Kangaroo

84. When a bottle of soda water is opened, carbon dioxide escapes, producing a fizz. This is due to:

(A) Decrease in solubility on decreasing temperature

(B) Decrease in solubility on increasing temperature

(C) Decrease in solubility on decreasing pressure

(D) Decrease in solubility on increasing pressure

85. The three levels of biodiversity are:

(A) Genetic, species and biome

(B) Molecular, species and biome

(C) Genetic, population and ecosystem

(D) Genetic, species and ecosystem

86. Which is/are the abiotic components of an ecosystem?

(A) Soil

(B) Protein

(C) Carbon

(D) All of the above

FreeJobAlert.com

Join Whatsapp
www.freejobalert.com Free Job Alert .com
Download App

87. Which of the following organism breathes from skin?

(A) Snake

(B) Earthworm

(C) Monkey

(D) Humans

88. Glycolysis process occurs in which part of the cell?

(A) Cytoplasm

(B) Nucleus

(C) Mitochondria

(D) Chloroplast

89. In amoeba food is digested in the:

(A) Food vacuole

(B) Mitochondria

(C) Pseudopodia

(D) Chloroplast

90. Who among the following is the invention of J.C. Bose?

(A) Electron

(B) Wavelength theory of light

(C) Cosmic radiation

(D) Ultra short radio waves

91. The electron's distribution into the atomic orbitals is called as:

(A) Electronic order

(B) Electronic distribution

(C) Electronic filing

FreeJobAlert.com

Join Whatsapp
www.freejobalert.com Free Job Alert .com
Download App

(D) Electronic configuration

92. Which type of elements are poor conductors of heat and electricity?

(A) Metals

(B) Non-metals

(C) Gases

(D) None of these

93. Which law describes the orbits of planets around the sun?

(A) Newton's law

(B) Faraday's law

(C) Kepler's law

(D) Kirchoff's law

94. Which of the following conditions is most favourable for converting a gas into a liquid?

(A) High pressure, low temperature

(B) Low pressure, low temperature

(C) Low pressure, high temperature

(D) High pressure, high temperature

95. Which of the following is not a true amphibian animal?

(A) Tortoise

(B) Frog

(C) Toad

(D) Salamander

FreeJobAlert.com

Join Whatsapp
www.freejobalert.com Free Job Alert .com
Download App

SECTION-V: TEACHING-LEARNING ENVIRONMENT IN SCHOOLS

96. Who was the first Indian to win an individual medal in Olympics?

(A) Milkha Singh

(B) Karnam Malleshwari

(C) P.T. Usha

(D) K.D. Jadhav

97. Which of the following is/are linked with the financial sector of India and controlled by the Reserve Bank of India (RBI)?

(A) Commercial Bank

(B) Money lenders

(C) Stock exchange operations

(D) All of the above

98. Being the science of wisdom, philosophy aims at:

(A) Search for activity

(B) Search of reality

(C) Search of probability

(D) Search of utility

99. Consider the following statements regarding the foundational pillars in NEP 2020:

i. Accessibility,

ii. Affordability,

iii. Accountability,

iv. Quality,

v. Equity,

FreeJobAlert.com

Join Whatsapp
www.freejobalert.com Free Job Alert .com
Download App

vi. Access.

(A) i, ii, iii, iv only

(B) i, ii, iii only

(C) i, ii, iii, iv, v

(D) i, ii, iii, iv, v, vi

100. What are the classes which cover at "Middle Stage" according to NEP 2020 new curricular structure?

(A) Class 11 to 12

(B) Class 06 to 08

(C) Class 09 to 12

(D) Class 06 to 09

101. Symposium is a type of:

(A) Discovery method

(B) Discussion method

(C) Lecture method

(D) Demonstration method

102. Why is teacher training necessary?

(A) Increase teaching skill

(B) Understand methods of school organisation

(C) Upgrade knowledge of content

(D) All of the above

103. The four main divisions of philosophy are metaphysics, epistemology, axiology and:

(A) Bioethics

(B) Logic

FreeJobAlert.com

Join Whatsapp
www.freejobalert.com Free Job Alert .com
Download App

(C) Aesthetics

(D) Categorical logic

104. Emotions and cognition are _____ each other.

(A) Completely separate from

(B) Independent of

(C) Inter-woven with

(D) Not related to

105. Problem of wastage and stagnation is primarily related to which level of education?

(A) Secondary level

(B) Primary level

(C) Special education

(D) Higher secondary level

106. _____ means something that can be used to help achieve an aim.

(A) Replacement

(B) Resource

(C) Source

(D) Foundation

107. 'Rule of law' is important because:

(A) It helps in the control of administration

(B) It provides protection

(C) It lays down rule and regulation

(D) Above all

FreeJobAlert.com

Join Whatsapp
www.freejobalert.com Free Job Alert .com
Download App

108. In a classroom, an effective listener:

(A) Resists distractions

(B) Seeks diversions

(C) Prefers message filtering

(D) Judges the message delivery style

109. Utility and change are the basic principles of:

(A) Realism

(B) Naturalism

(C) Pragmatism

(D) Idealism

110. To bring harmony among all the elements of programmes:

(A) Coordination

(B) Planning

(C) Commanding

(D) Organisation

111. Which of the following is the nature of curriculum?

(A) Critical

(B) Creative

(C) Conservative

(D) All of the above

FreeJobAlert.com

Join Whatsapp
www.freejobalert.com Free Job Alert .com
Download App

112. Curriculum is:

(A) Course

(B) Syllabus

(C) Co-curricular activities

(D) Overall activities of institution

113. Peer group is a group whose members share:

(A) Similar values

(B) Similar playground

(C) Similar circumstances

(D) Similar study circle and books

114. Learning is a natural activity of:

(A) Learners

(B) Teachers

(C) Individuals

(D) Living organism

115. Teaching learning process is a journey from:

(A) Concrete to abstract

(B) Known to unknown

(C) Simple to complex

(D) All

FreeJobAlert.com

Join Whatsapp
www.freejobalert.com Free Job Alert .com
Download App

116. Effectiveness of teaching has to be judged in terms of:

(A) Syllabus Coverage

(B) Students interest

(C) Use of teaching aids in the classroom

(D) Learning outcomes of students

117. Learning may be:

(A) Formal

(B) Informal

(C) Formal & Informal

(D) None of the above

118. The main task of educational computer is:

(A) Preservation of data

(B) Scoring the answer

(C) Analysis of data

(D) All of the above

119. In which approach of team building, leader forms an artificial team where members interact, discuss and learn from other member behaviours:

(A) Team roles approach

(B) Simulation approach

(C) Action research approach

(D) Role negotiation approach

FreeJobAlert.com

Join Whatsapp
www.freejobalert.com
Free Job Alert .com
Download App

120. In what sense teacher provide mentor leadership?

(A) He uses his mental capacities for teaching

(B) He imparts knowledge to students

(C) He imparts life skills to students

(D) He influences his learner with his own mental attitude, knowledge skill and character

FreeJobAlert.com